Date: _____ Name: _____

The Effects of External Forces on a House

A - House

B - Snow Covered House

C - Collapsing House

C - Collapsed House

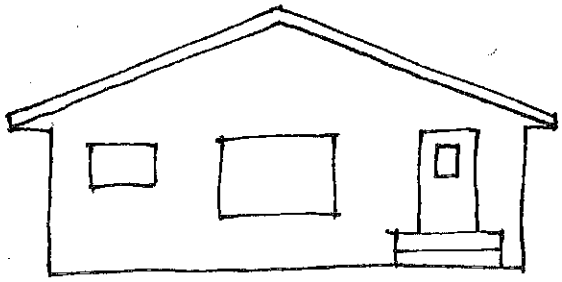

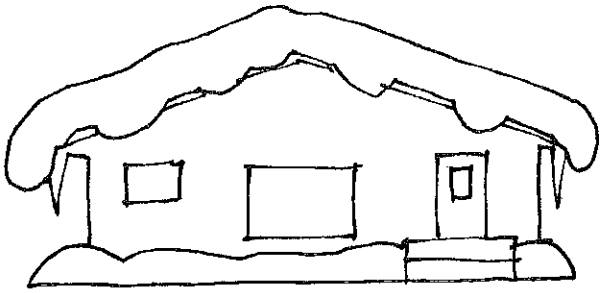

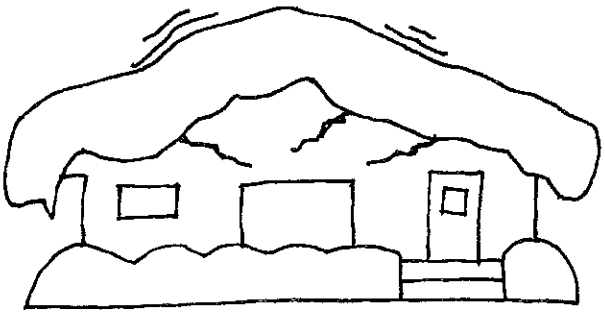

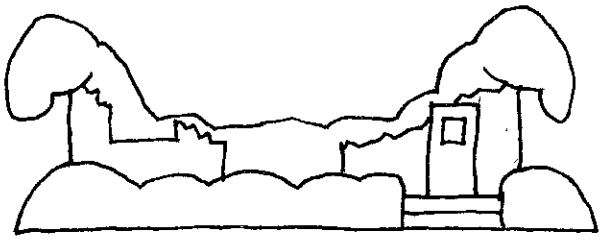

Describe the differences between these diagrams, and explain your use of vector arrows.

_____

_____

_____

The Effects of External Forces On A House

Portage & Main Press, 2004, Hands-On Science, Level 7, ISBN: 978-1-55379-025-9